Sensing, Computing, Actuating
Lecture 7 - AD/DA conversion

Exercise 1: Electronic control unit

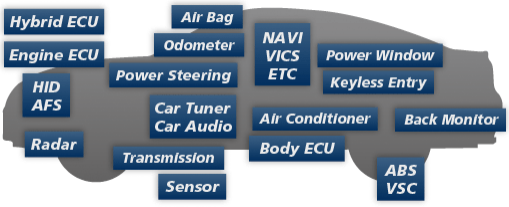

Figure 1: Applications of electronic control units (ECUs).

Electronic control units (ECUs) are commonly used in modern vehicles. The are used to control one or more of the electrical systems or subsystems inside a vehicle. The are often used to control for example the airbags, engine, and powertrain of a car. Other applications of ECUs are shown in Figure 1. Some modern cars contain up-to 80 ECUs and it is expected that this number will increase even further in the future. A micro-processor is often used at the heart of an ECU. Figure 2 shows the block diagram of the Freescale MPC5634M ECU. This ECU uses contains several micro-processors that can be used to run the digital signal processing and control algorithms that are needed to control the operation of a vehicle. These micro-processors process data that has been read by sensors. Typically, the sensors deliver an analog signal while the processor operates on a digital data stream. To connect these two components, the analog sensor value should first be digitized. For this purpose, the ECU contains an analog-to-digital converter (ADC). The ECU shown in Figure 2 contains two ADCs that are both able to perform an analog-to-digital conversion with a 12-bit resolution within 1μs. Hence, these ADCs can both output 1 million samples per second. They are based on the idea of successive approximation.

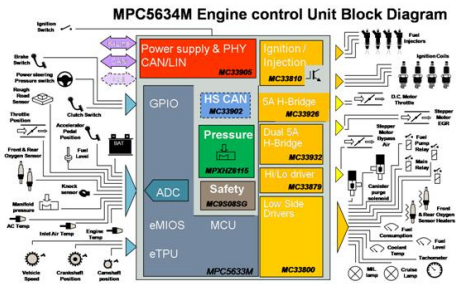

Figure 2: Electronic control unit (ECU) with ADC.

(a) A 5-bit DA converter has a voltage output. For a binary input of 10100, an output voltage of 12 mV is produced. What is the output voltage when the binary input is 11100?

(b) An 8-bit DA converter has a step size of 5 mV. What is the full-scale output voltage (i.e., maximal

output voltage) of the DA converter?

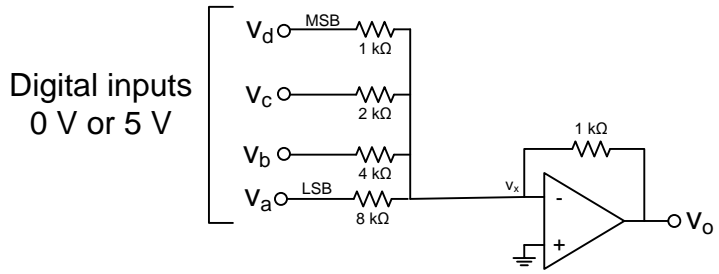

Figure 3: DA converter using summing op-amp.

(c) Show that the output voltage v_o of the DA converter shown in Figure 3 is equal to:

$$v_o = -(v_d + 0.5v_c + 0.25v_b + 0.125v_a)$$

(d) What is the resolution of the DA converter shown in Figure 3?

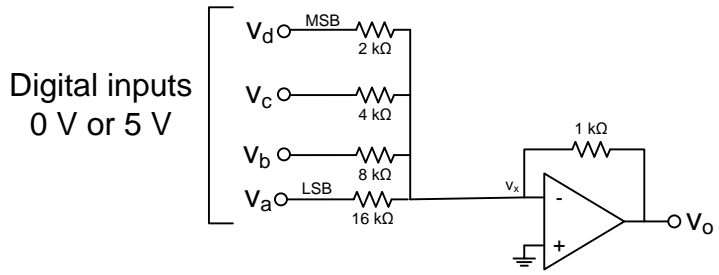

Figure 4: Alternative DA converter.

(e) What is the weight (contribution) of each input bit in the output voltage of the DA converter shown in Figure 4?

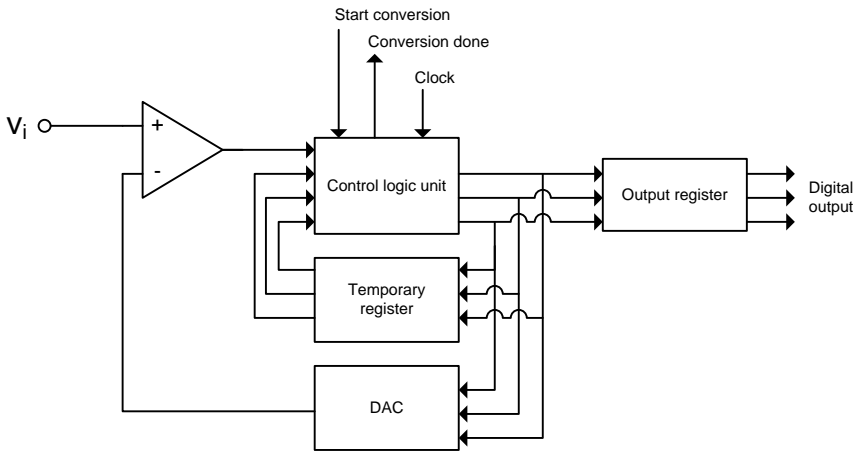

Figure 5: Successive approximation ADC.

(f) Figure 5 shows a successive approximation ADC that uses an 8-bit DAC which has a conversion range of 0 V to 5.12 V. Draw the ADC transfer curve (binary input versus v_i) showing all relevant values.

(g) Assume that $v_i = 1.64$ V. Draw the DAC output (labels and levels) and its binary input for the first five bits tested. (*Hint:* calculate the weight of each bit.)

(h) What is the main advantage of a successive approximation ADC over a dual-slope ADC?